1.

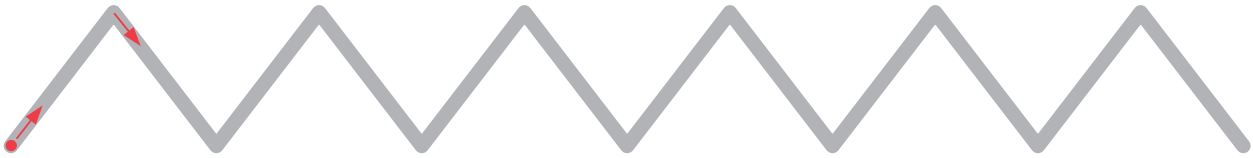

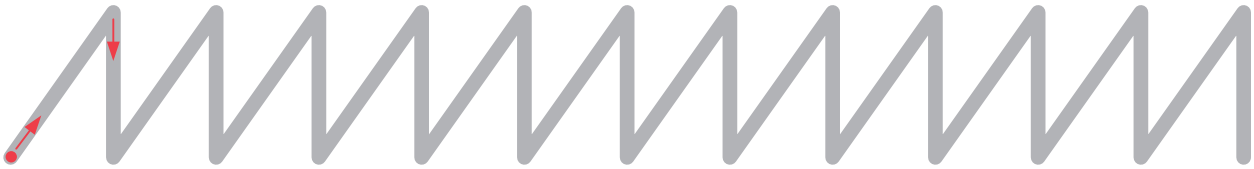

Spure nach.

2.

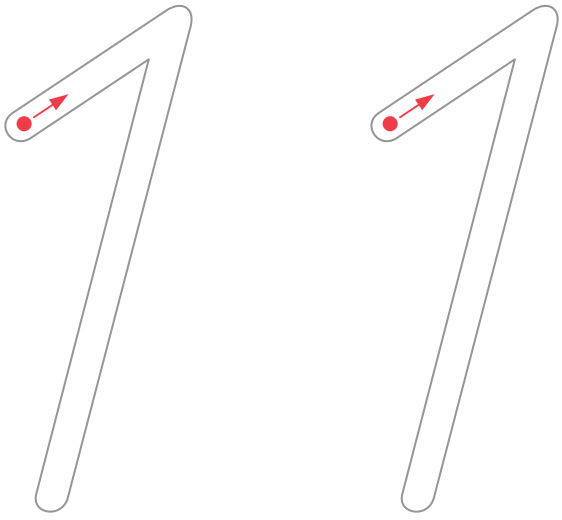

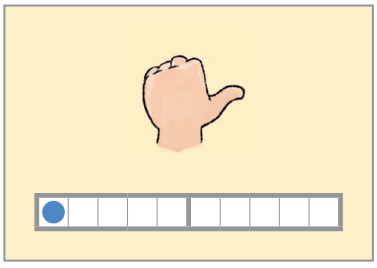

Spure nach.

3.

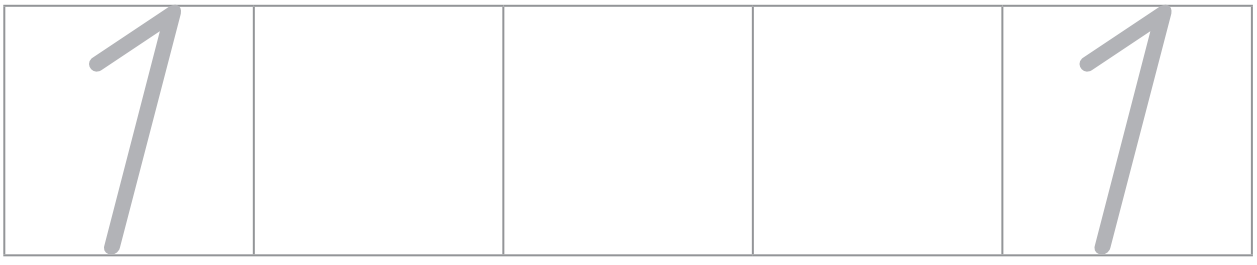

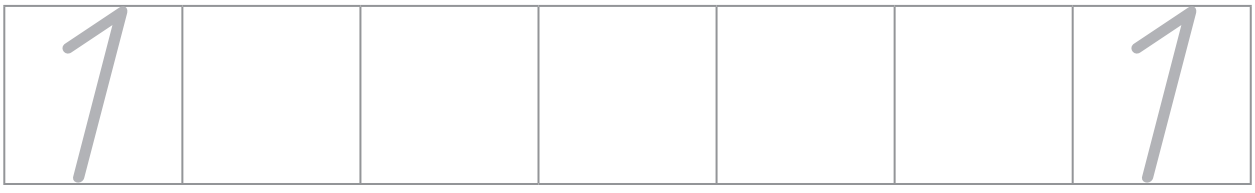

Schreibe.

1, 2 Ziffer 1 nachspuren
3 Ziffer 1 nachspuren und schreiben

Leseprobe „Das Mathebuch 1 – Förderheft“ · Bestell-Nr. 1507-48 · © Mildenberger Verlag

1.

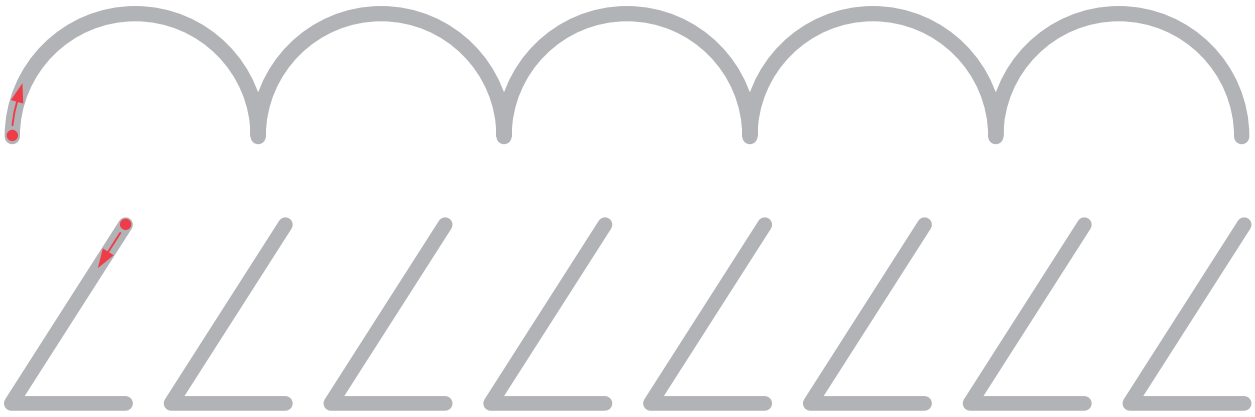

Spure nach.

2.

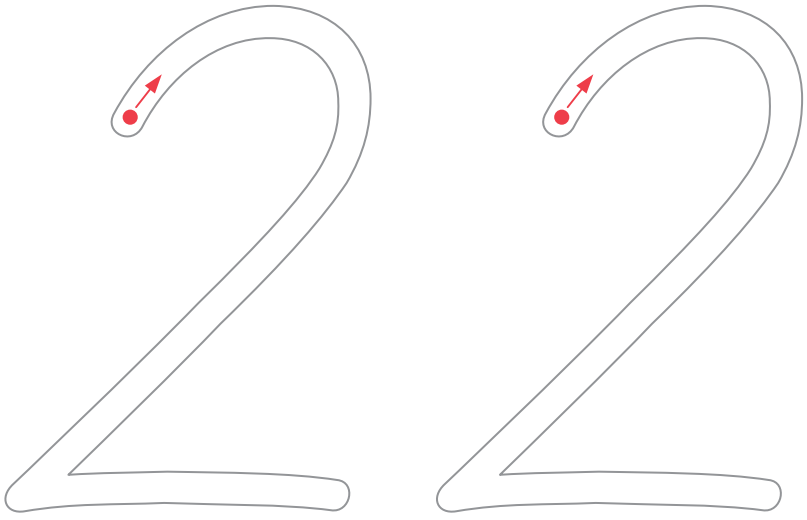

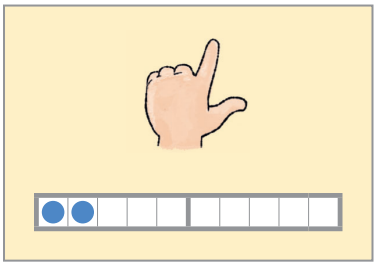

Spure nach.

3.

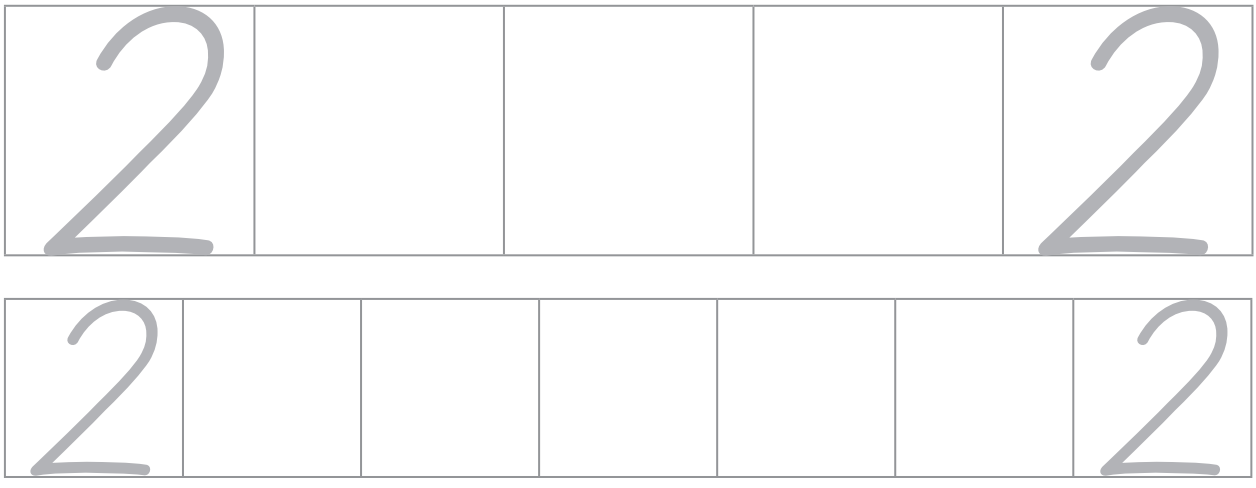

Schreibe.

Leseprobe „Das Mathebuch 1 – Förderheft“ · Bestell-Nr. 1507-48 · © Mildenberger Verlag

1.

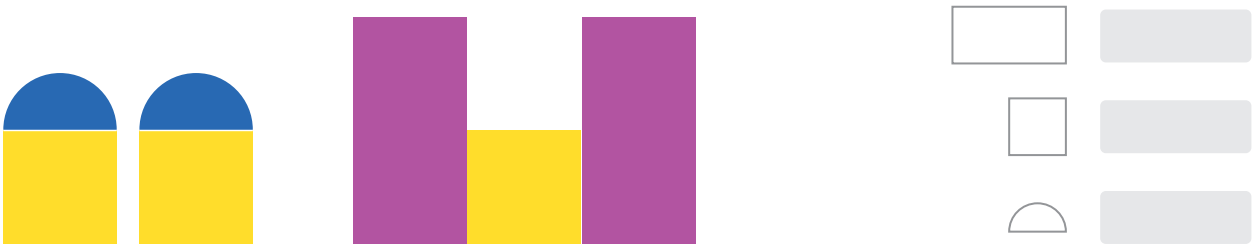

Lege nach. Zähle und trage ein.

2.

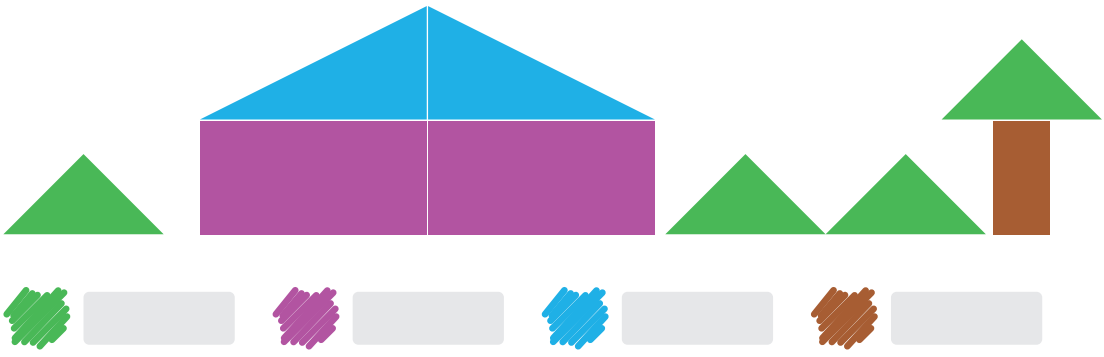

Lege nach. Zähle und trage ein.

3.

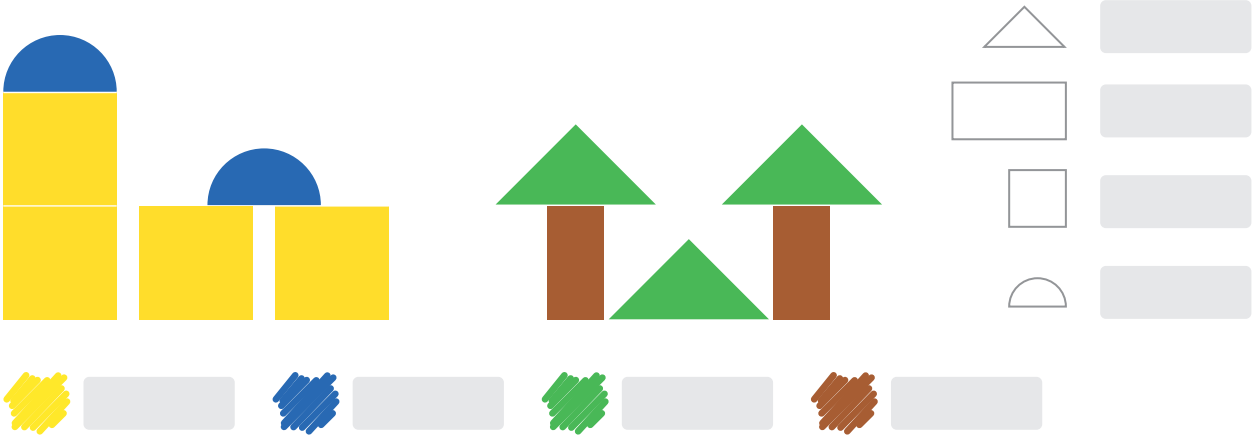

Lege nach. Zähle und trage ein.

Leseprobe „Das Mathebuch 1 – Förderheft“ · Bestell-Nr. 1507-48 · © Mildenberger Verlag

Strichlisten mit Fünferbündelung

1.

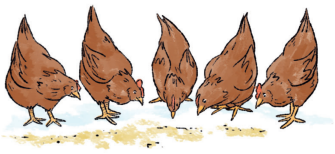

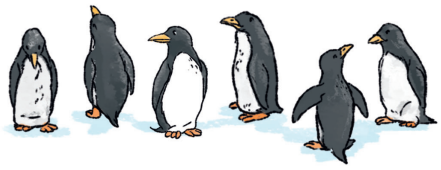

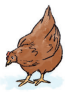

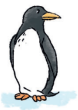

Zähle und trage ein.

2.

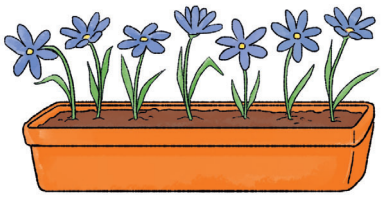

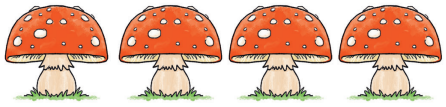

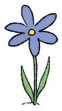

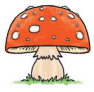

Zähle und trage ein.

3.

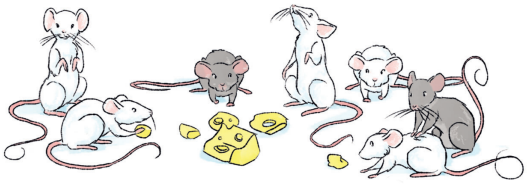

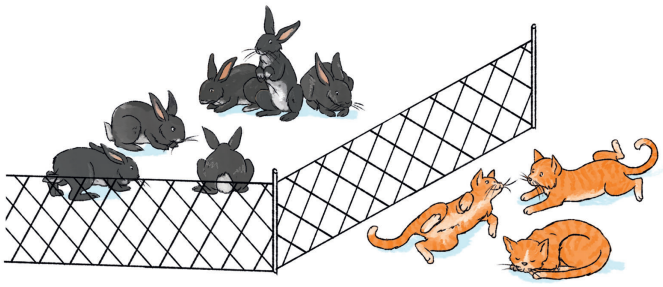

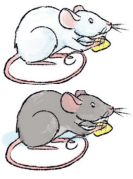

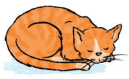

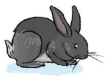

Zähle und trage ein.

1–3 Bei Strichlisten Fünferbündelung berücksichtigen

Leseprobe „Das Mathebuch 1 – Förderheft“ · Bestell-Nr. 1507-48 · © Mildenberger Verlag

Anzahlen bestimmen

1.

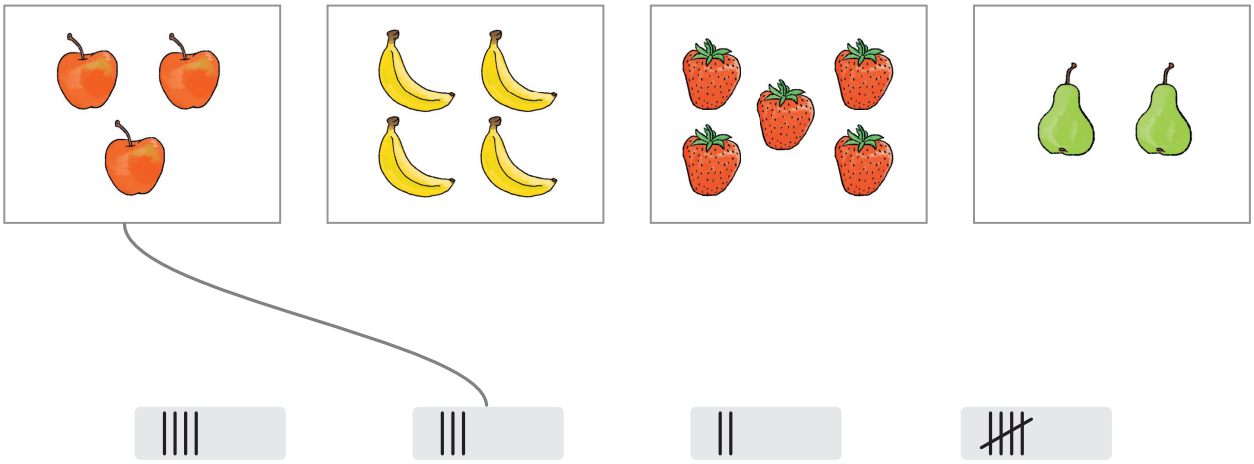

Verbinde.

2.

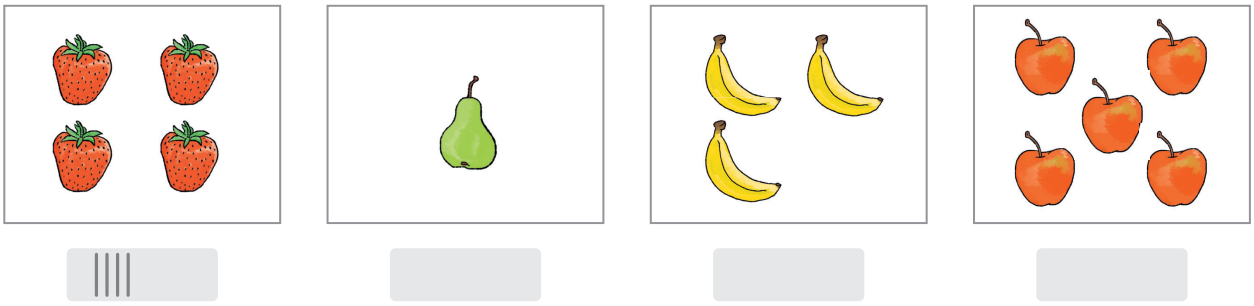

Zähle und trage ein.

3.

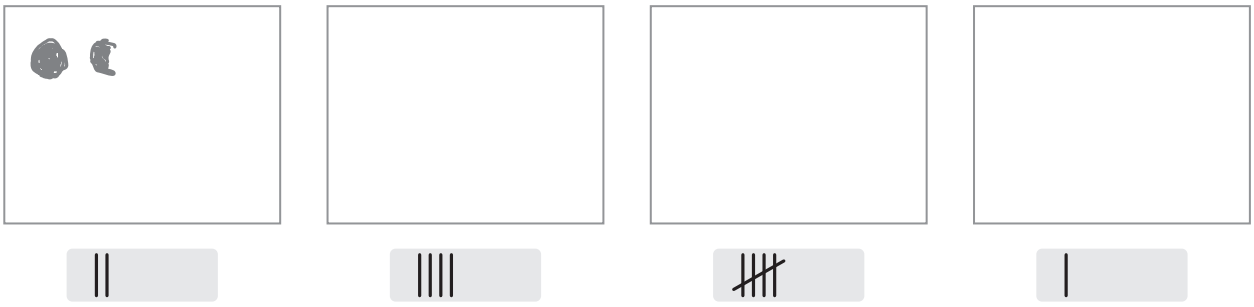

Zähle und male.

4.

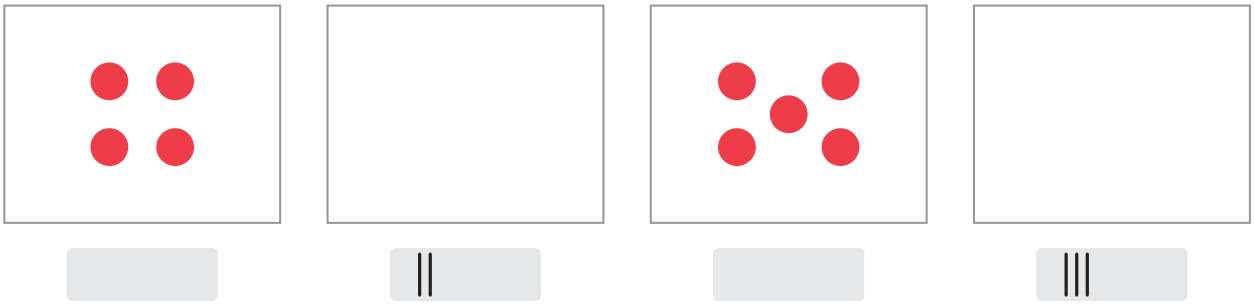

Fülle aus.

2,4 Bei Strichlisten Fünferbündelung berücksichtigen

Leseprobe „Das Mathebuch 1 – Förderheft“ · Bestell-Nr. 1507-48 · © Mildenberger Verlag

1.

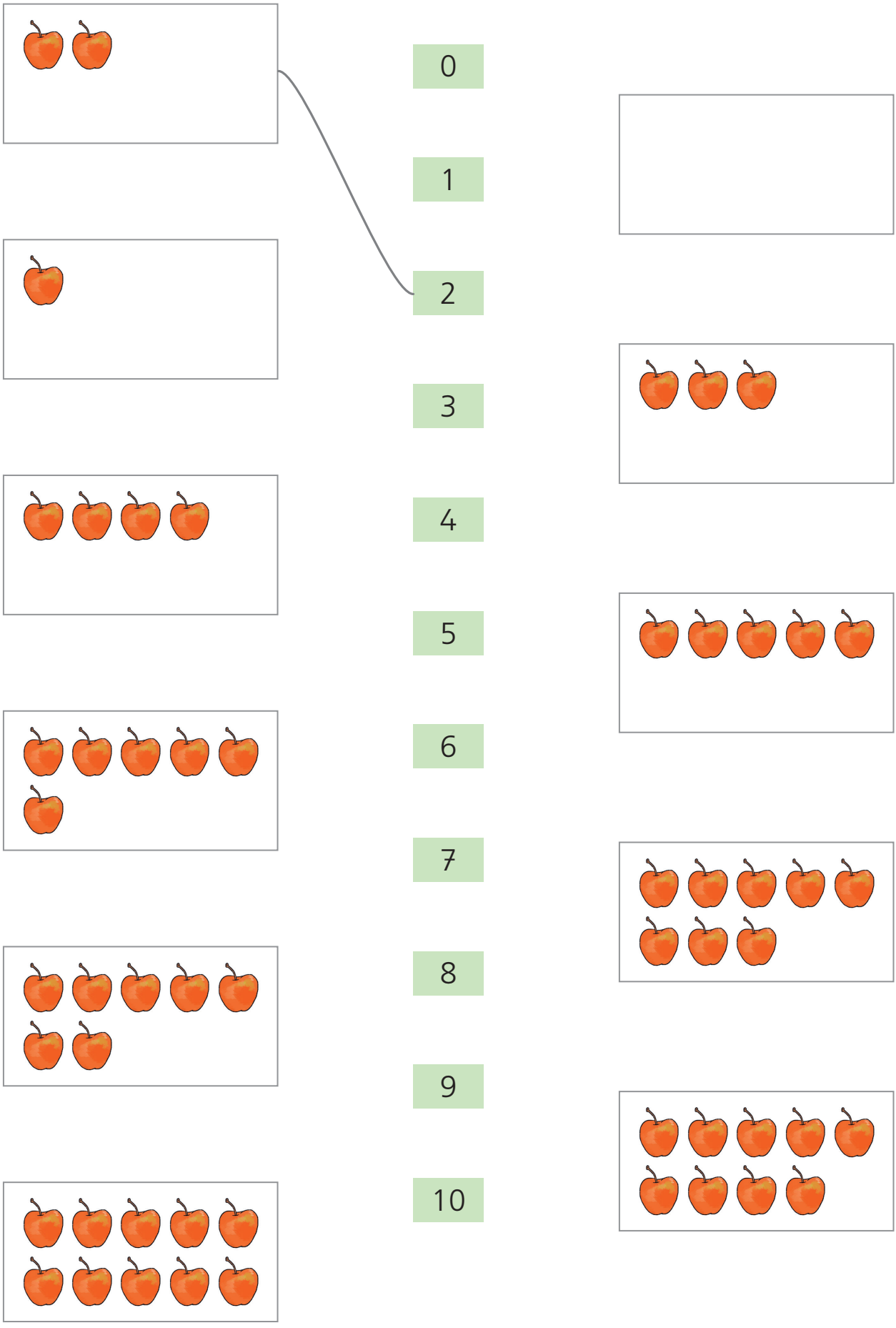

Verbinde mit der richtigen Zahl.

Leseprobe „Das Mathebuch 1 – Förderheft“ · Bestell-Nr. 1507-48 · © Mildenberger Verlag

1. Baue nach. Vergleiche. Setze ein: >, < oder =

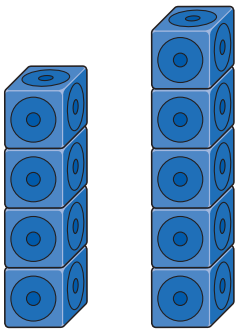

4 ◯ ☐

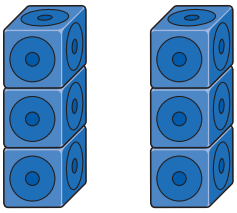

☐ ◯ ☐

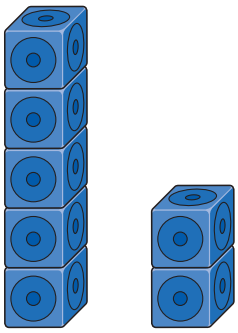

☐ ◯ ☐

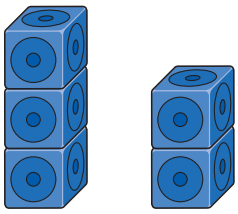

☐ ◯ ☐

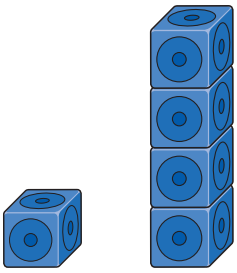

☐ ◯ ☐

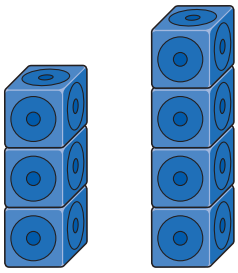

☐ ◯ ☐

2. Zähle und male. Setze ein: >, < oder =

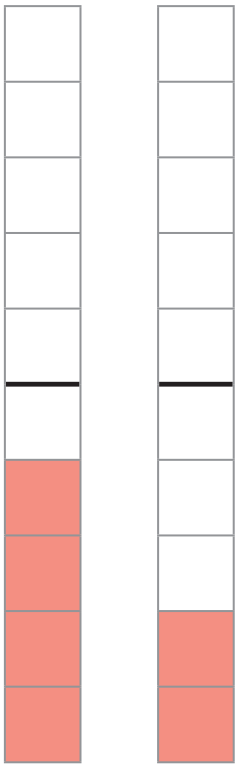

☐ ◯ ☐

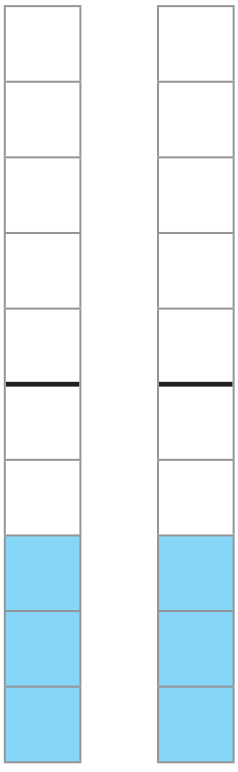

☐ ◯ ☐

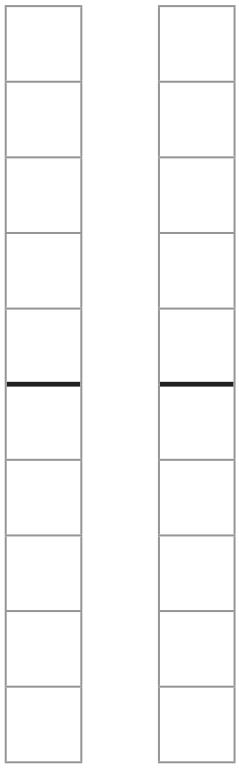

2 ◯ 4

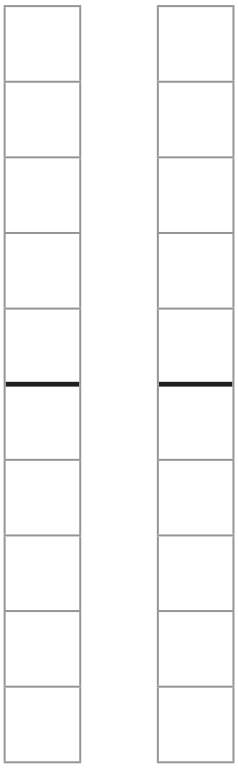

6 ◯ 7

1 Steckwürfel verwenden

Leseprobe „Das Mathebuch 1 – Förderheft“ · Bestell-Nr. 1507-48 · © Mildenberger Verlag

Einkaufen und bezahlen

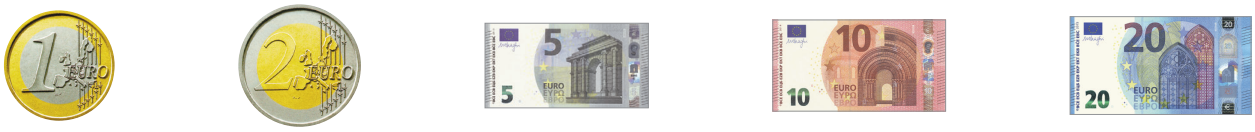

1.

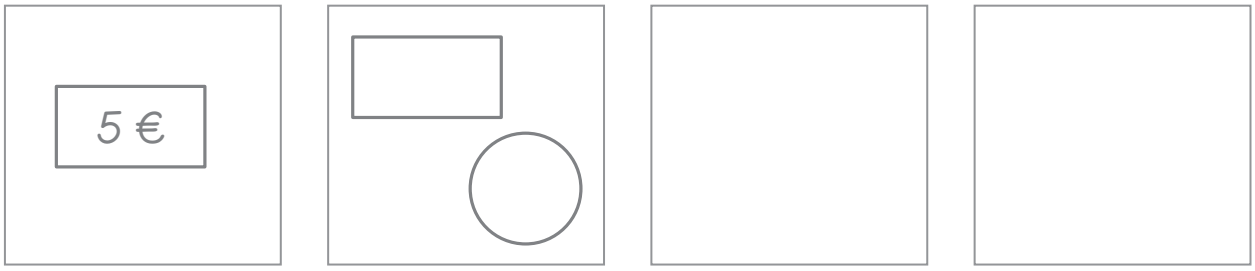

Male.

5 € 7 € 11 € 15 €

2.

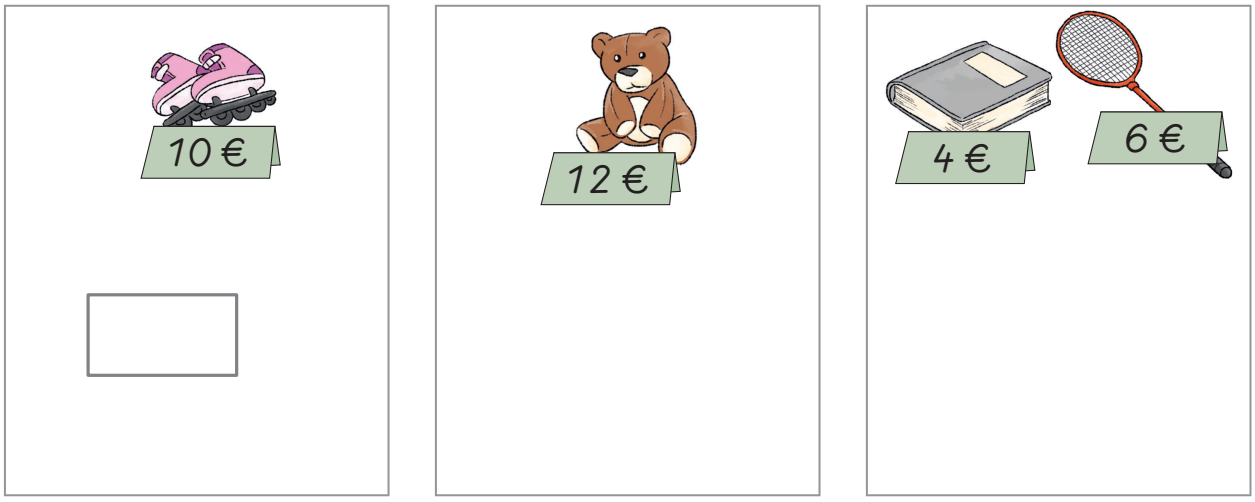

Wie viel kostet es? Lege, male und schreibe.

Es kostet ____ €. Es kostet ____ €. Es kostet ____ €.

3. Reicht das Geld? Kreuze an.

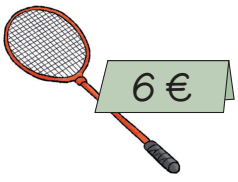

Du hast: 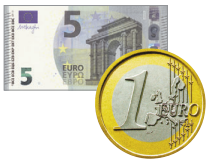

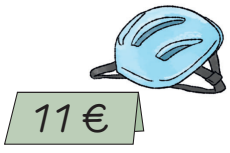

Reicht das Geld?
- ja
- nein

Du hast: 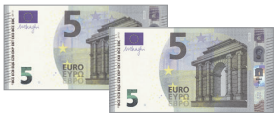

Reicht das Geld?
- ja
- nein

1 Beim Legen sind mehrere Lösungen möglich
2 Spielgeld verwenden; mehrere Lösungen sind möglich

Leseprobe „Das Mathebuch 1 – Förderheft“ · Bestell-Nr. 1507-48 · © Mildenberger Verlag

1.

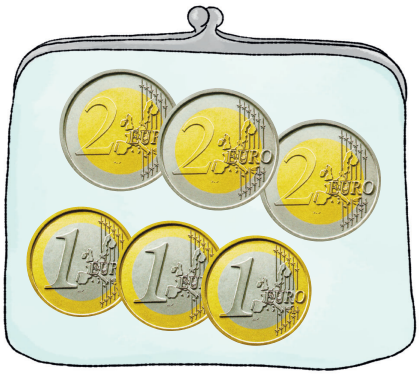

Wie viel Euro bleiben übrig? Schreibe, rechne und male.

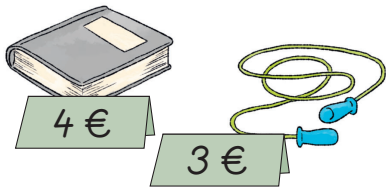

Du kaufst:

€ + € = €

€

€ bleiben übrig.

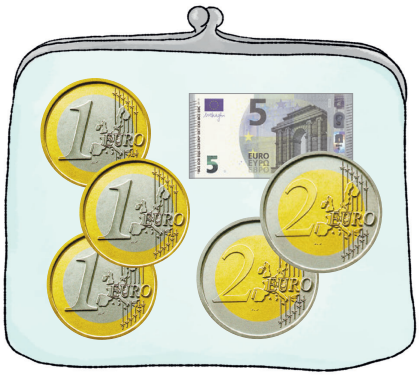

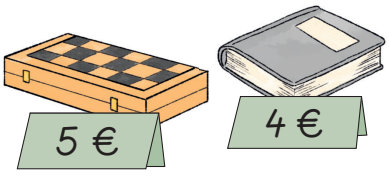

Du kaufst:

€ + € = €

€

€ bleiben übrig.

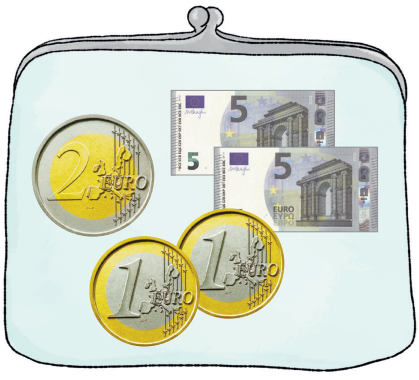

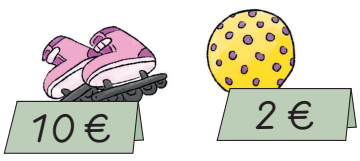

Du kaufst:

€ + € = €

€

€ bleiben übrig.

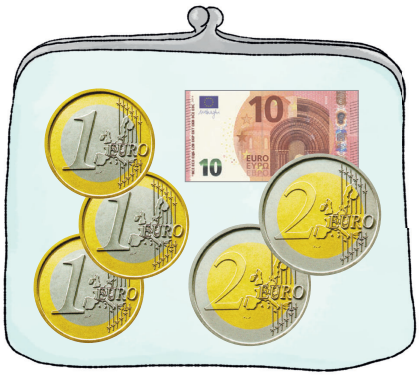

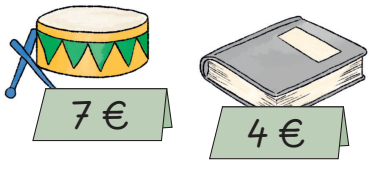

Du kaufst:

€ + € = €

€

€ bleiben übrig.

1 Ggf. Spielgeld verwenden; zum Teil sind mehrere Lösungen möglich

Leseprobe „Das Mathebuch 1 – Förderheft“ · Bestell-Nr. 1507-48 · © Mildenberger Verlag

1.

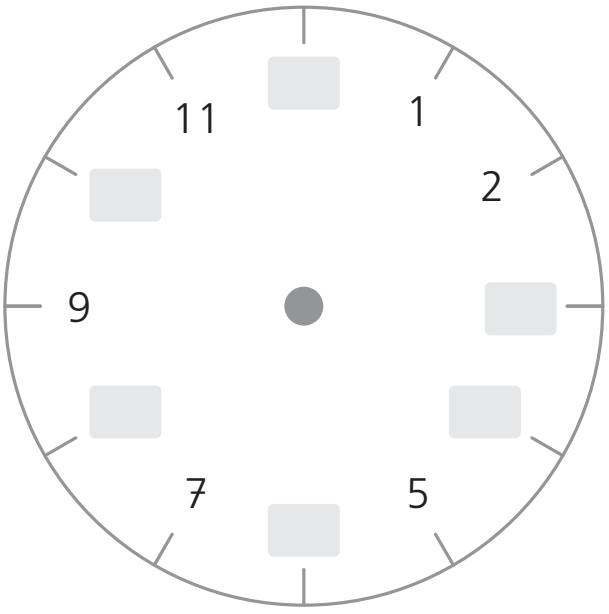

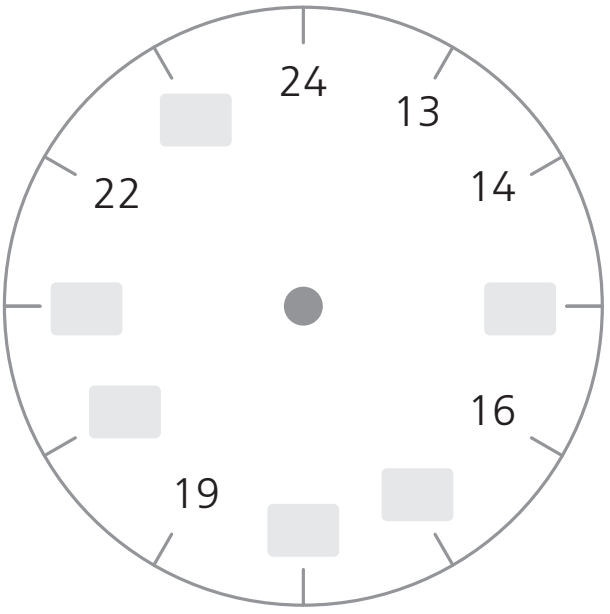

Trage ein.

2.

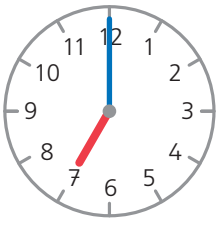

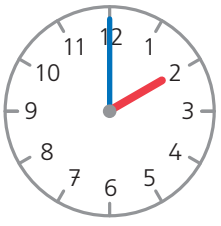

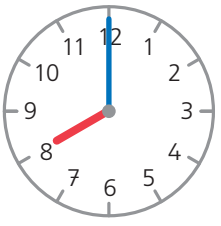

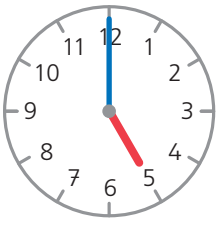

Trage ein.

7 Uhr
19 Uhr

Uhr
Uhr

Uhr
Uhr

Uhr
Uhr

3.

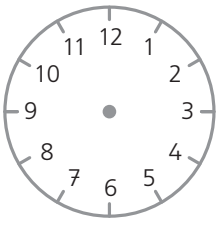

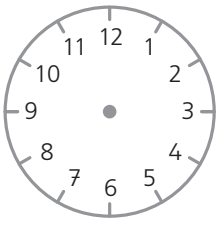

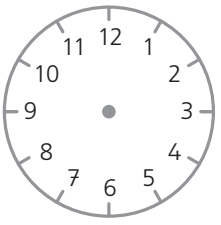

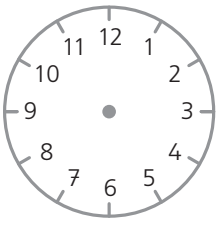

Male die Zeiger. Trage ein.

9 Uhr
21 Uhr

1 Uhr
Uhr

Uhr
23 Uhr

6 Uhr
Uhr

Leseprobe „Das Mathebuch 1 – Förderheft“ · Bestell-Nr. 1507-48 · © Mildenberger Verlag