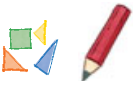

–	2	–	–

Wie viele?	Wovon?	Insgesamt
2	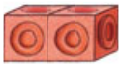	4
3	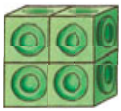	
5	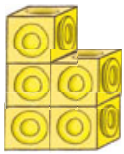	
2	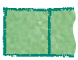	6
7		14
	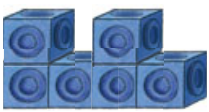	24

Tabelle vervollständigen (Multiplikator ermitteln, Würfelgebäude zeichnen, Gesamtanzahl der Würfel berechnen) Zur Überprüfung der Lösung Figuren mit Steckwürfeln nachbauen

1, 2, 3

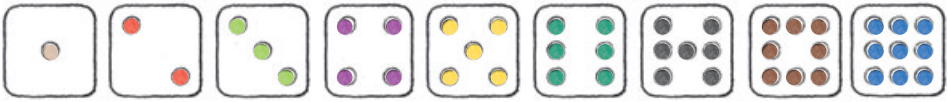

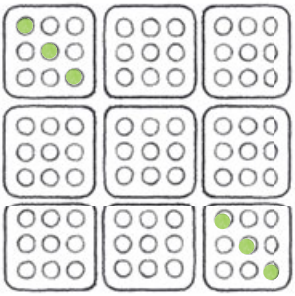

2 · 3 = 6

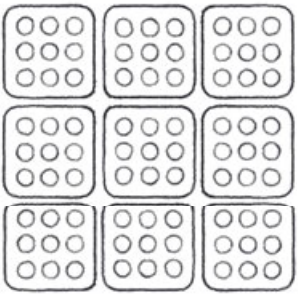

3 · 2 =

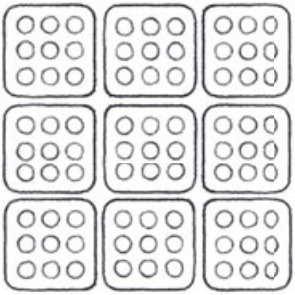

3 · 5 =

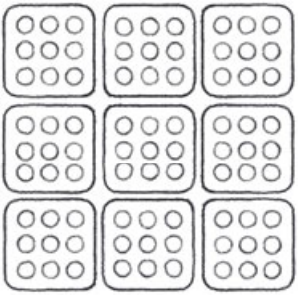

1 · 8 =

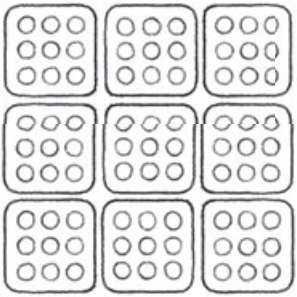

5 · 4 =

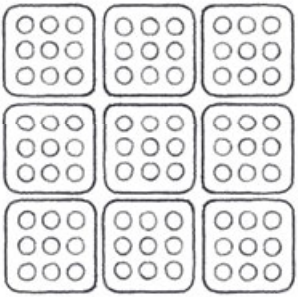

2 · 6 =

1, 2, 3

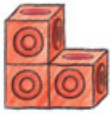

3

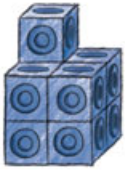

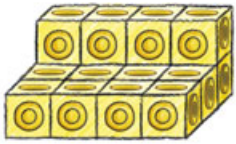

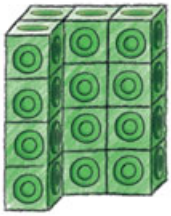

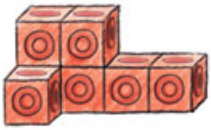

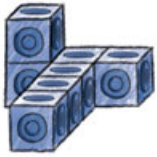

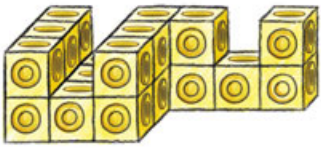

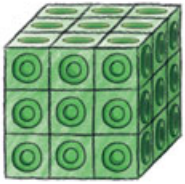

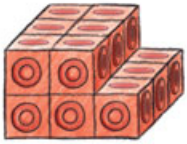

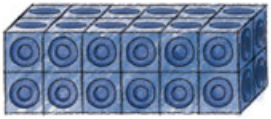

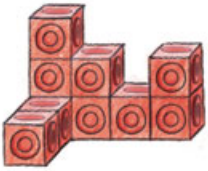

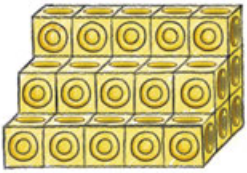

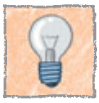

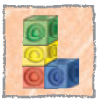

Anzahl der Steckwürfel ermitteln und eintragen

Zur Überprüfung der Lösung Figuren mit Steckwürfeln nachbauen

1, 2, 3

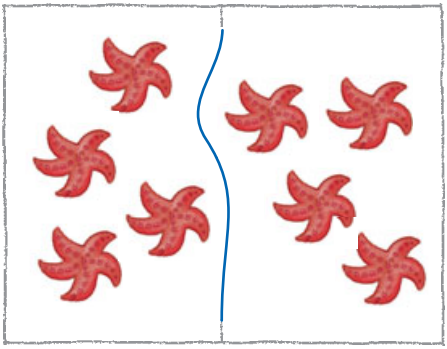

4 = 4

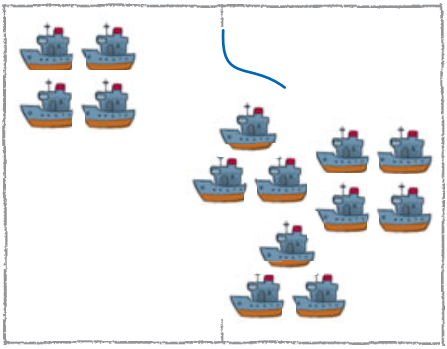

=

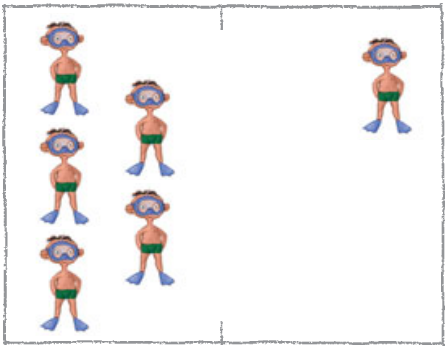

=

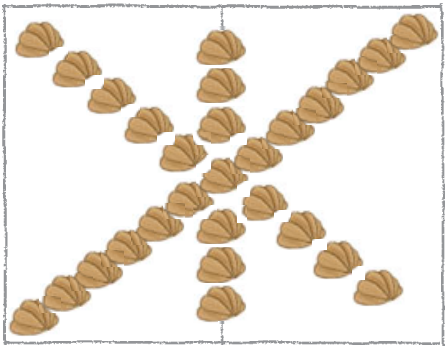

=

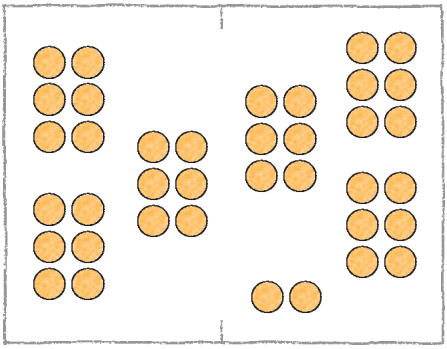

=

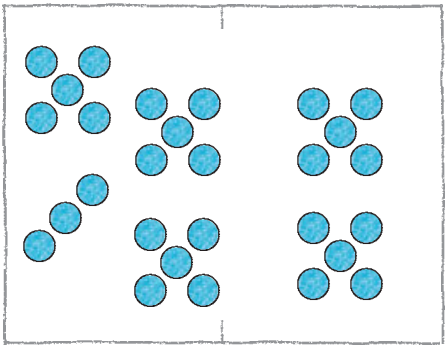

=

Feld mit einer Linie so teilen, dass die Anzahl rechts und links gleich ist und Lösung eintragen

1, 2, 3

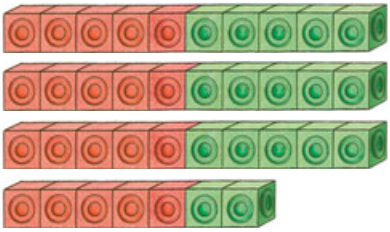

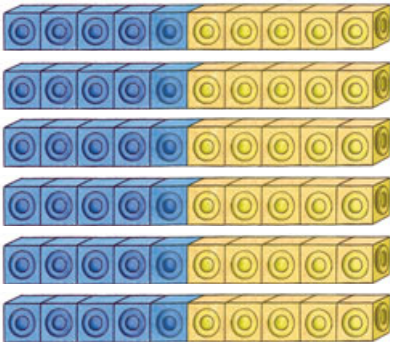

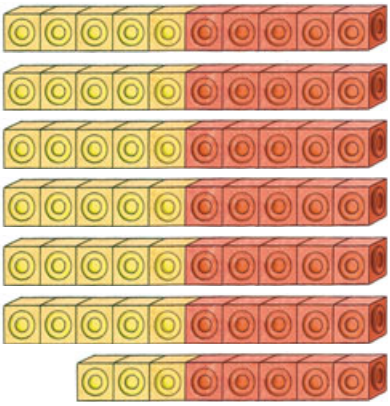

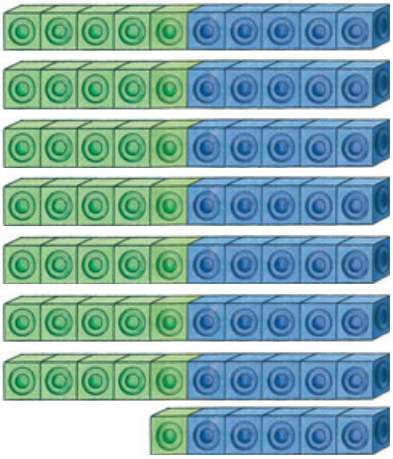

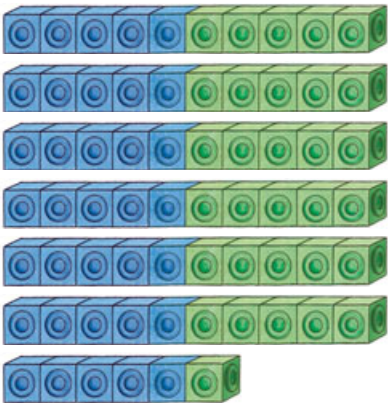

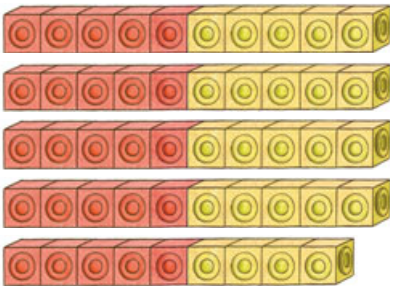